CCSS Geometry Name: _____

CW 1.1 Visualizing Shapes

1.

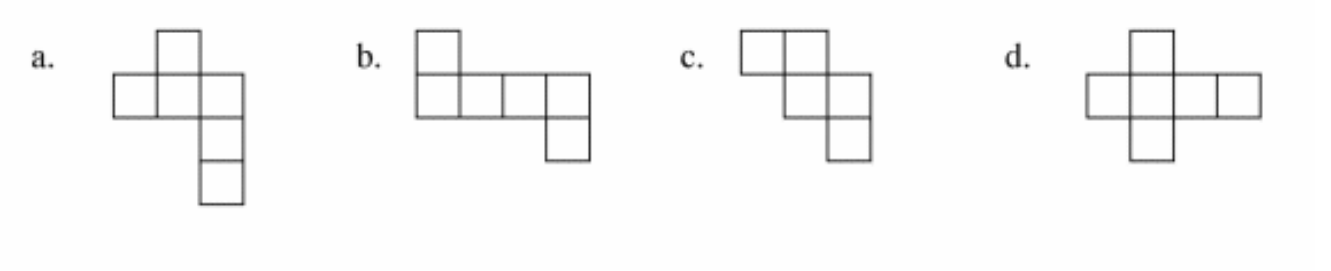

Which of the nets (diagrams) below would make a box with a lid if folded? Explain.

2. How would the following words look if you held this paper up in a mirror? Draw them.

a. GEO **b. STAR** **c. WOW**

3.

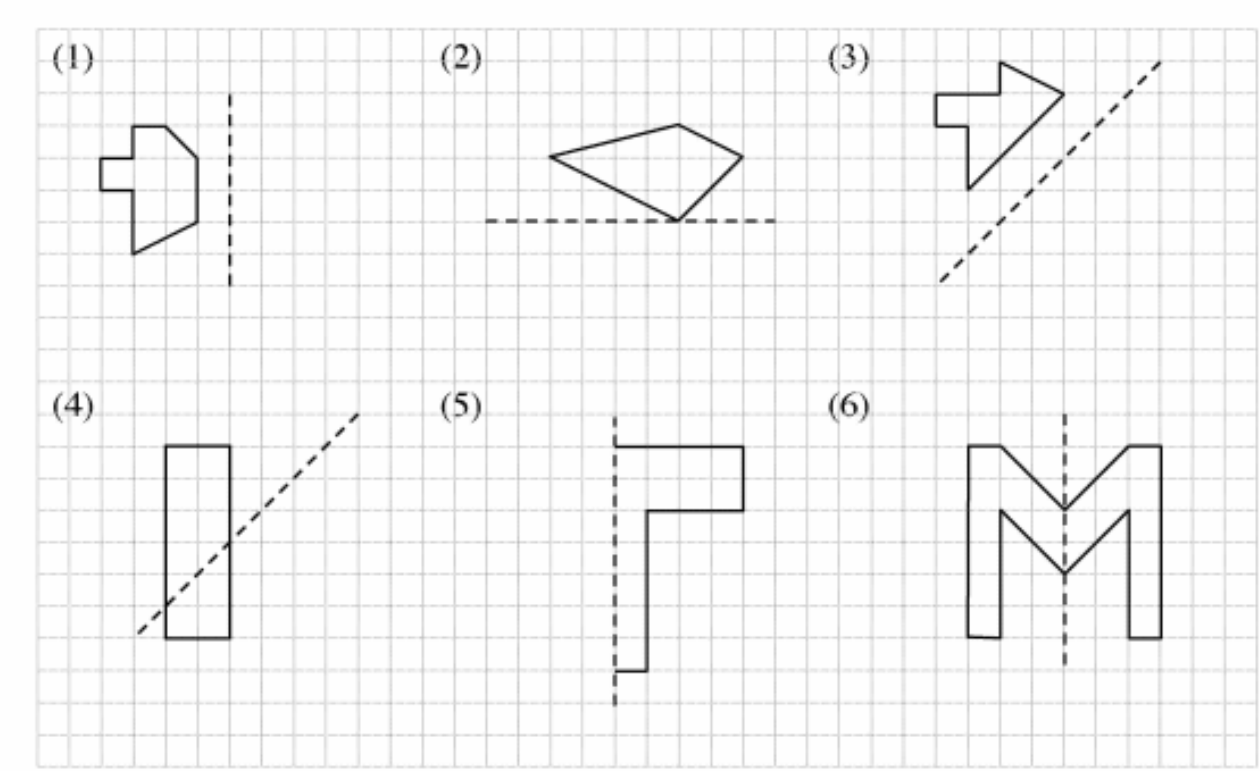

What would the following shapes look like if they were REFLECTED over the line? Draw them.